**Cambridge Assessment International Education**
Cambridge International General Certificate of Secondary Education (9–1)

**BIOLOGY** **0970/12**

Paper 1 Multiple Choice (Core) **October/November 2019**

**45 minutes**

Additional Materials: Multiple Choice Answer Sheet
Soft clean eraser
Soft pencil (type B or HB is recommended)

**READ THESE INSTRUCTIONS FIRST**

Write in soft pencil.
Do not use staples, paper clips, glue or correction fluid.
Write your name, centre number and candidate number on the Answer Sheet in the spaces provided unless this has been done for you.
DO **NOT** WRITE IN ANY BARCODES.

There are **forty** questions on this paper. Answer **all** questions. For each question there are four possible answers **A**, **B**, **C** and **D**.
Choose the **one** you consider correct and record your choice in **soft pencil** on the separate Answer Sheet.

**Read the instructions on the Answer Sheet very carefully.**

Each correct answer will score one mark. A mark will not be deducted for a wrong answer.
Any rough working should be done in this booklet.
Electronic calculators may be used.

This document consists of **16** printed pages.


© UCLES 2019


https://xtremepape.rs/

**1**

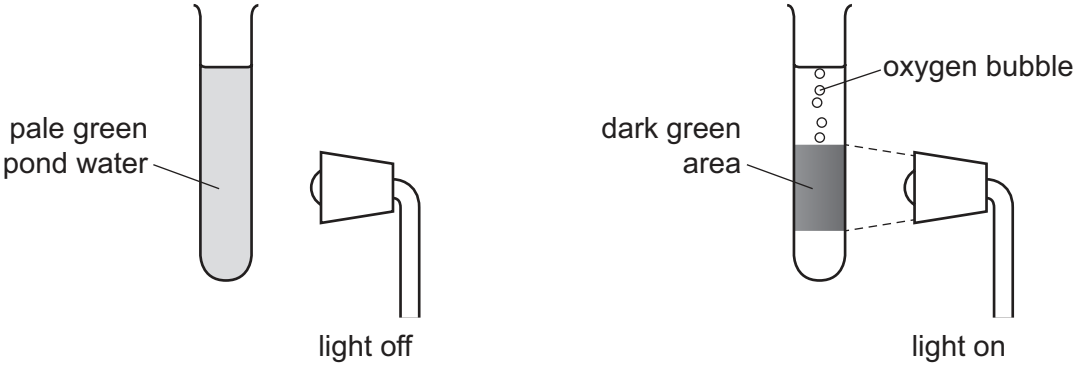

The diagrams show a test-tube containing pond water. The green colour is caused by microorganisms that have chloroplasts.

Which characteristics of living organisms are shown?

**A** excretion, growth and movement

**B** movement, nutrition and sensitivity

**C** nutrition, reproduction and respiration

**D** reproduction, sensitivity and growth

**2** Which shows an organism that has been named using the binomial system?

**A** *Brown seaweed*

**B** *Polar bear*

**C** *Red fox*

**D** *Vulpes vulpes*

**3**

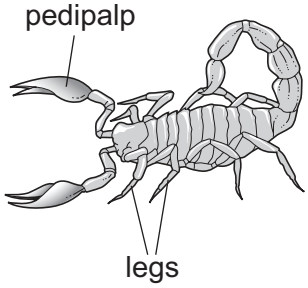

The diagram shows an arthropod.

To which group does it belong?

**A** arachnids

**B** crustaceans

**C** insects

**D** myriapods



https://xtremepape.rs/

**4** Which features do animal cells share with plant cells?

| | chloroplast | cytoplasm | nucleus |
|---|---|---|---|
| **A** | ✓ | ✓ | ✓ |
| **B** | ✓ | ✗ | ✓ |
| **C** | ✗ | ✓ | ✓ |
| **D** | ✗ | ✗ | ✗ |

key
✓ = yes
✗ = no

**5**

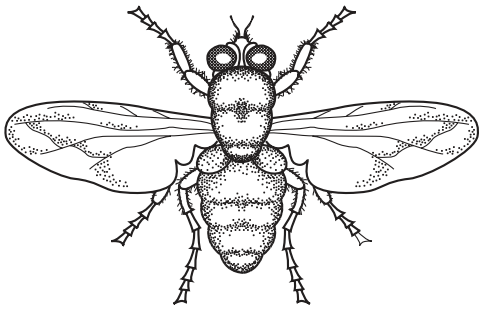

The diagram shows an animal.

Use the key to identify the animal.

1 wings present ..... go to 2
  wings absent ..... go to 3
2 one pair of wings visible ..... **A**
  two pairs of wings visible ..... **B**
3 three pairs of legs ..... **C**
  four pairs of legs ..... **D**

**6** At which level of organisation is a root?

**A** organ

**B** organ system

**C** organism

**D** tissue



https://xtremepape.rs/

**7** Some pieces of potato were placed in a very concentrated sugar solution. Other pieces of potato were placed in distilled water.

What happened to the mass of the potato pieces in the two liquids?

| | mass of the potato pieces in a very concentrated sugar solution | mass of the potato pieces in distilled water |
|---|---|---|
| **A** | decreased | decreased |
| **B** | decreased | increased |
| **C** | increased | decreased |
| **D** | increased | increased |

**8** Which identifies the chemical elements found in proteins?

| | carbon | hydrogen | oxygen | nitrogen |
|---|---|---|---|---|
| **A** | ✓ | ✓ | ✓ | ✓ |
| **B** | ✓ | ✓ | ✓ | ✗ |
| **C** | ✓ | ✗ | ✓ | ✗ |
| **D** | ✗ | ✓ | ✗ | ✓ |

key
✓ = present
✗ = absent

**9** A student carries out a test to see whether the solution in a test-tube contains protein.

Which row shows the correct food test and a positive result?

| | name of test | colour seen with a positive result |
|---|---|---|
| **A** | Benedict's test | blue-black |
| **B** | Benedict's test | purple |
| **C** | biuret test | blue-black |
| **D** | biuret test | purple |



https://xtremepape.rs/

**10**

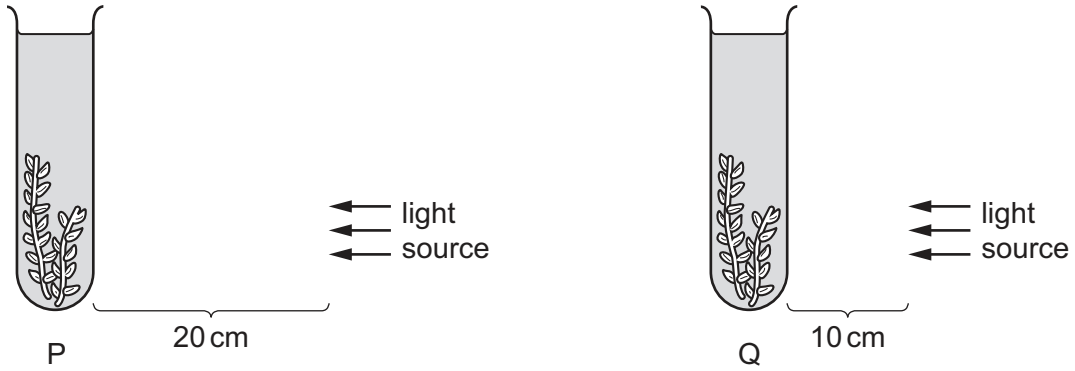

The diagram shows an experiment investigating the effect of light intensity on an aquatic plant.

Photosynthesis occurred in both test-tube P and test-tube Q. Both test-tubes were kept at the same temperature. The number of bubbles produced in test-tube P was 12 bubbles per minute.

What is the most likely number of bubbles produced in one minute in test-tube Q?

**A** 0 **B** 3 **C** 12 **D** 48

**11** In which situation would insulin secretion usually increase?

**A** after eating a meal

**B** hearing a loud bang immediately behind you

**C** listening to music

**D** reading a book

**12**

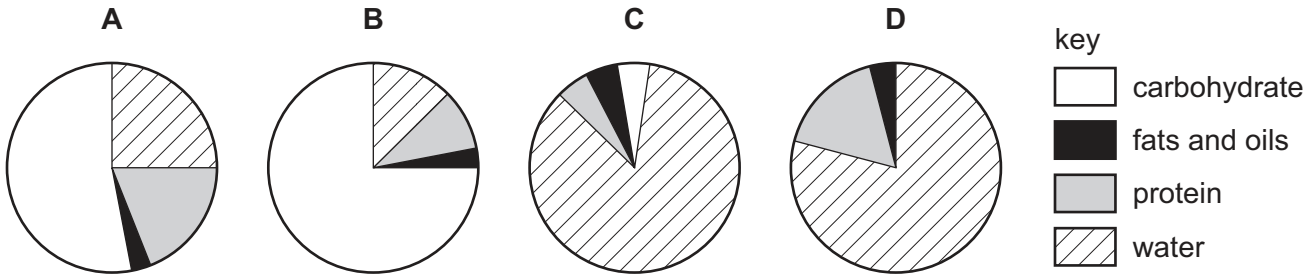

The pie charts show the composition of 100 g of four different foods.

Which food provides the most energy?

https://xtremepape.rs/

**13**

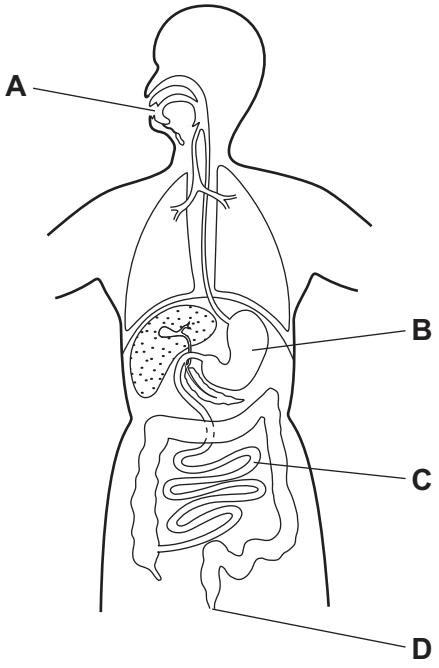

The diagram shows the digestive system.

Where does egestion take place?

**14**

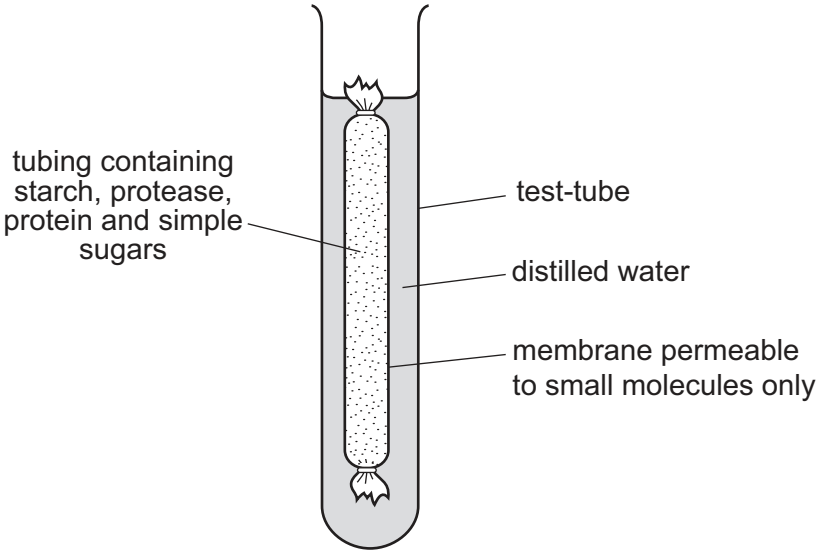

The diagram shows an experiment kept at room temperature.

What is present in the water surrounding the membrane after 45 minutes?

**A** amino acids and simple sugars

**B** protein and amino acids

**C** protein and simple sugars

**D** starch and simple sugars



https://xtremepape.rs/

**15**

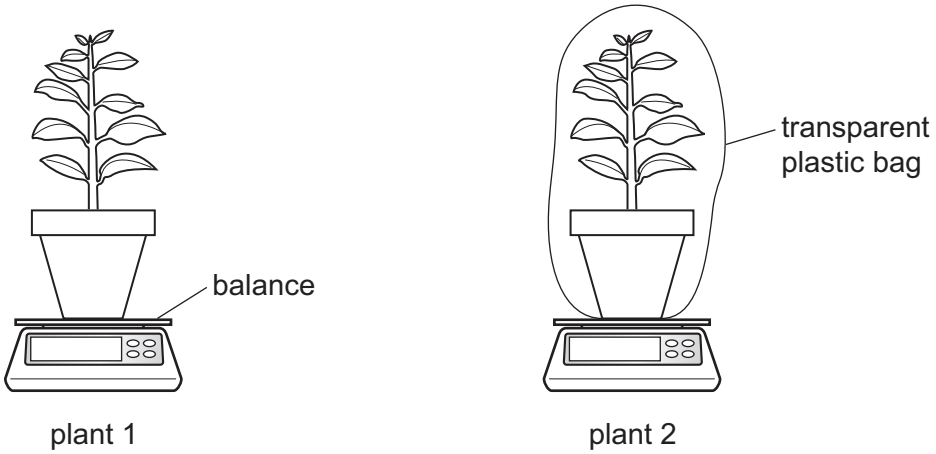

The diagram shows an experiment to investigate transpiration.

Plant 1 is not covered. Plant 2 and its pot are covered by a transparent plastic bag.

The mass of each plant and its pot is measured. The masses are measured again after two hours.

What is the result?

**A** The mass of both plants decreases by the same percentage.

**B** The mass of both plants stays the same.

**C** The mass of plant 1 decreases more than the mass of plant 2.

**D** The mass of plant 2 decreases more than the mass of plant 1.



https://xtremepape.rs/

**16**

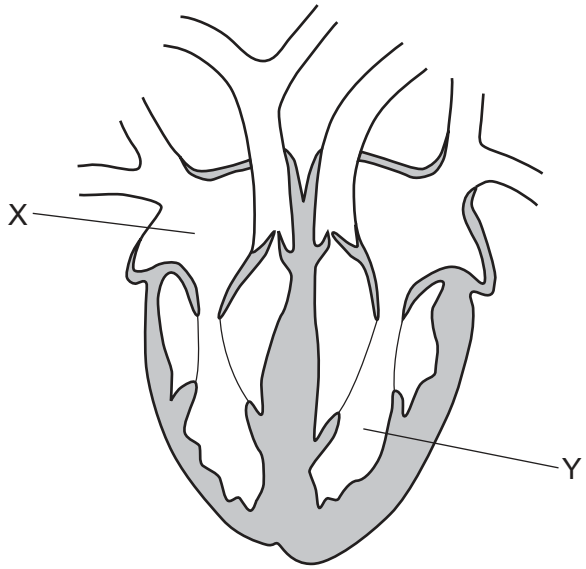

The diagram shows a vertical section through a human heart.

What are X and Y?

| | X | Y |
|---|---|---|
| **A** | left atrium | right ventricle |
| **B** | left ventricle | right atrium |
| **C** | right atrium | left ventricle |
| **D** | right ventricle | left atrium |

**17** Which factor increases the risk of developing coronary heart disease?

**A** low fat diet

**B** regular exercise

**C** relaxation

**D** smoking

**18** The body has several defence mechanisms to protect the body against disease.

Which is a chemical barrier?

**A** hair in the nose

**B** mucus

**C** skin

**D** white blood cells



https://xtremepape.rs/

**19**

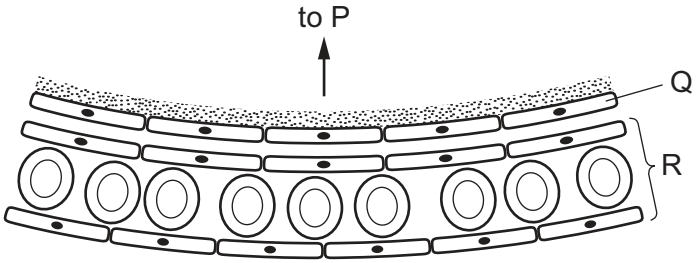

The diagram shows part of the human gas exchange system.

Which row identifies P, Q and R?

| | P | Q | R |
|---|---|---|---|
| **A** | alveolus wall | capillary wall | vein |
| **B** | bronchiole | alveolus wall | capillary |
| **C** | capillary | layer of moisture | bronchiole |
| **D** | alveolus wall | bronchiole | capillary |

**20** When is respiration carried out by green plants?

**A** at all times

**B** at dusk and dawn only

**C** during the night only

**D** never

**21** Which process releases the most energy from one molecule of glucose?

**A** aerobic respiration

**B** anaerobic respiration in muscle

**C** anaerobic respiration in yeast

**D** photosynthesis



https://xtremepape.rs/

**22**

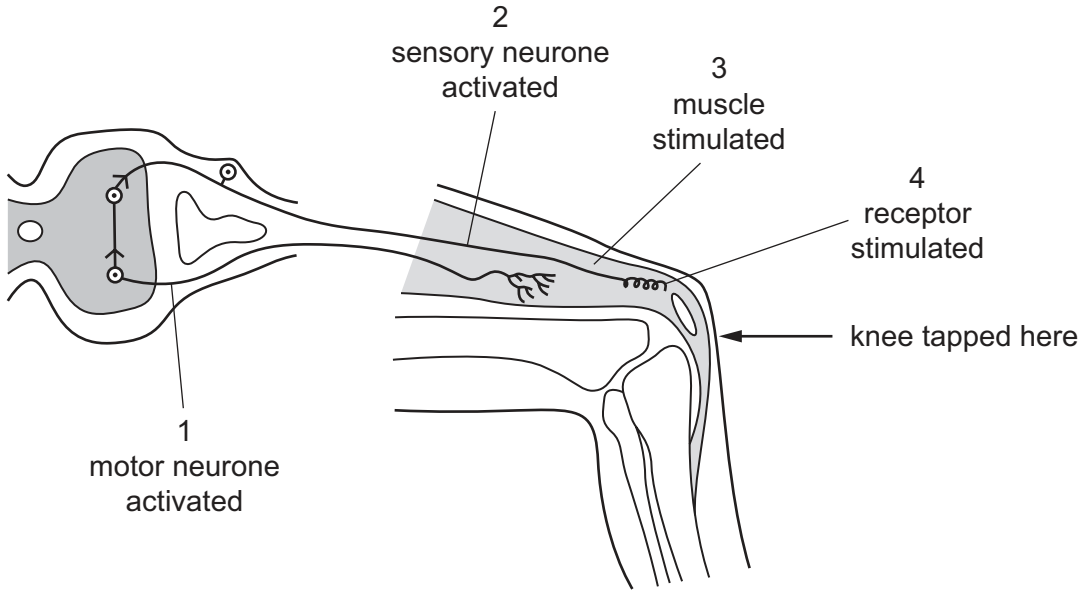

The diagram shows a simple reflex arc.

What is the correct order of events after the knee is tapped?

**A** 1 → 2 → 3 → 4

**B** 1 → 4 → 2 → 3

**C** 4 → 2 → 1 → 3

**D** 4 → 3 → 2 → 1

**23**

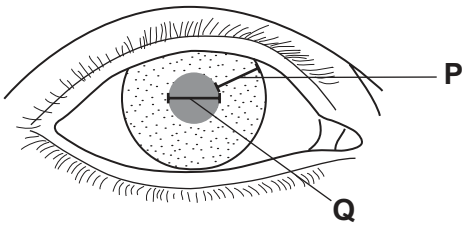

The diagram shows the eye of a person in a brightly-lit room.

What happens to distance **P** and distance **Q** when this person moves from the brightly-lit room into a dark room?

| | distance **P** | distance **Q** |
|---|---|---|
| **A** | decreases | increases |
| **B** | decreases | stays the same |
| **C** | increases | decreases |
| **D** | stays the same | increases |



https://xtremepape.rs/

**24**

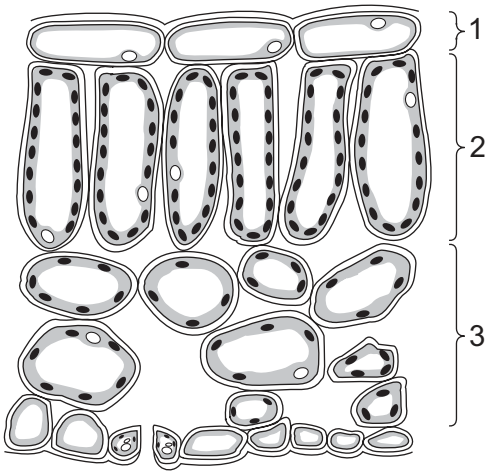

The diagram shows a leaf as seen in cross-section under the microscope.

What are tissues 1, 2 and 3?

| | 1 | 2 | 3 |
|---|---|---|---|
| **A** | epidermis | palisade mesophyll | spongy mesophyll |
| **B** | epidermis | spongy mesophyll | palisade mesophyll |
| **C** | palisade mesophyll | epidermis | spongy mesophyll |
| **D** | spongy mesophyll | palisade mesophyll | epidermis |



https://xtremepape.rs/

**25**

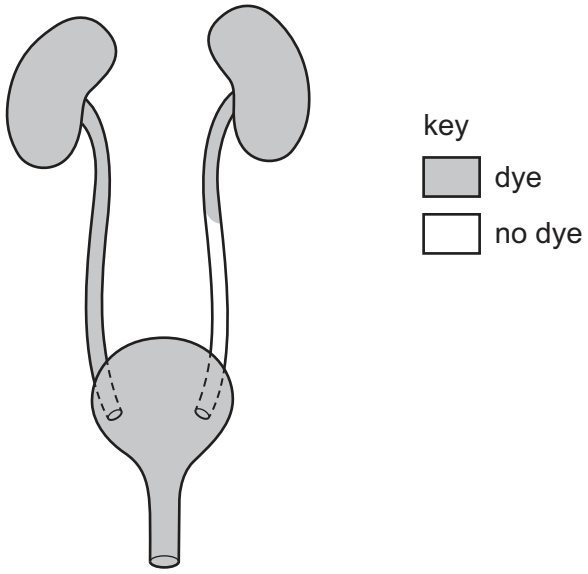

A patient has dye injected into the blood supply to his kidneys. The dye appears in his excretory system as shown.

Which part is blocked?

**A** the kidney

**B** the ureter

**C** the bladder

**D** the urethra

**26** Which organ secretes amylase?

**A** colon

**B** liver

**C** pancreas

**D** stomach

**27** What is essential for the germination of all seeds?

**A** light

**B** nutrients

**C** water

**D** photosynthesis



https://xtremepape.rs/

**28**

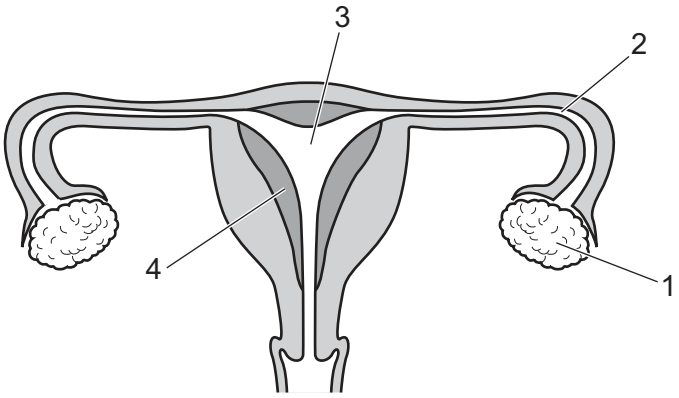

The diagram shows the female reproductive system.

Where does fertilisation normally occur?

**A** 1 and 2 **B** 2 only **C** 3 and 4 **D** 4 only

**29**

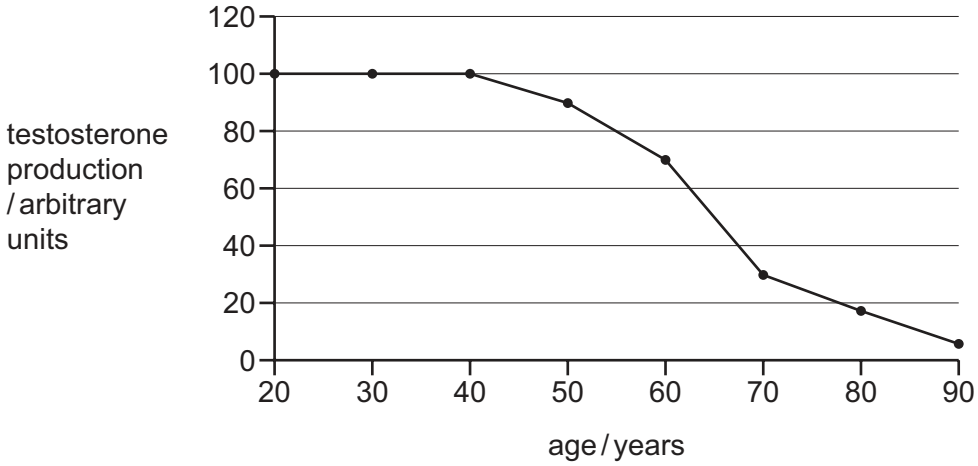

The graph shows the decline in testosterone production as men get older.

Which age range shows the greatest decline in testosterone production?

**A** 40 to 50 years

**B** 50 to 60 years

**C** 60 to 70 years

**D** 70 to 80 years

**30** A man has three sons.

What is the chance of his next child being a daughter?

**A** 0% **B** 25% **C** 50% **D** 100%



https://xtremepape.rs/

**31** Which statements about meiosis are correct?

| | produces genetically identical cells | involved in the production of gametes |
|---|---|---|
| **A** | ✓ | ✓ |
| **B** | ✓ | ✗ |
| **C** | ✗ | ✓ |
| **D** | ✗ | ✗ |

key
✓ = yes
✗ = no

**32** In a plant species, the allele for red flowers, R, is dominant to the allele for white flowers, r. Homozygous red-flowered plants, RR, are crossed with homozygous white-flowered plants, rr.

What is the colour of the flowers produced by the offspring of this cross?

**A** all red

**B** all white

**C** equal numbers of red and white

**D** three white to one red

**33** Different organisms have different adaptive features. For example, the anthers of wind-pollinated flowering plants have long filaments.

What is true of this adaptive feature?

**A** Filament length is not affected by genes.

**B** It gives the plant an advantage in any environment.

**C** Longer filaments attract more insects.

**D** It makes the plant more likely to reproduce.

**34** The statements describe aspects of selective breeding and natural selection.

Which statement applies **only** to selective breeding?

**A** Humans select individuals which have desirable features.

**B** Individuals pass their alleles to the next generation.

**C** There may be a large number of offspring produced.

**D** There is variation between individual offspring.



https://xtremepape.rs/

**35** Which diagram correctly shows the flow of energy?

**A** producers → consumers
producers → decomposers
consumers → decomposers

**B** consumers → producers → decomposers

**C** producers ← consumers
producers → decomposers
decomposers → consumers

**D** decomposers → consumers → producers

**36** The diagram shows a food chain.

Which organism is the secondary consumer?

| **A** | | **B** | | **C** | | **D** |
|---|---|---|---|---|---|---|
| grass | → | rabbit | → | fox | → | flea |

**37** Which process is part of the carbon cycle?

**A** combustion

**B** evaporation

**C** precipitation

**D** transpiration

**38** What is an example of genetic engineering?

**A** inserting genes into bacteria

**B** inserting insulin into bacteria

**C** spraying plants with herbicides

**D** using biological washing powders



https://xtremepape.rs/

**39** What are the possible effects of deforestation?

| | loss of soil | flooding | decrease in atmospheric carbon dioxide |
|---|---|---|---|
| **A** | yes | yes | no |
| **B** | yes | no | yes |
| **C** | no | yes | no |
| **D** | no | no | yes |

**40**

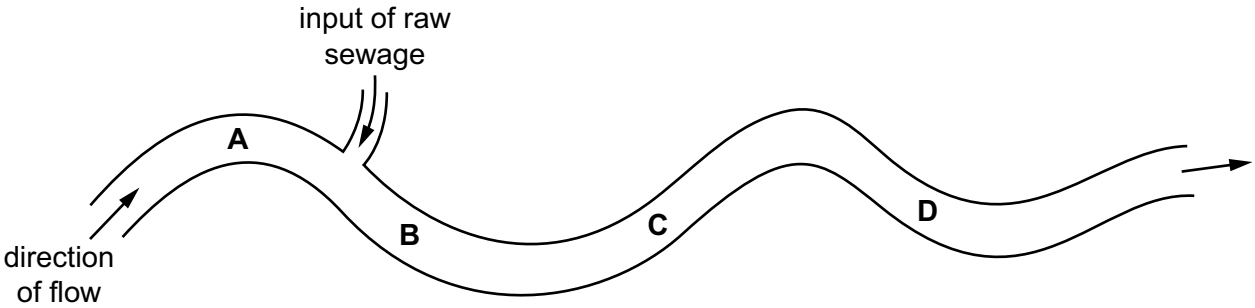

The bloodworm is an organism that is found in heavily polluted water.

The diagram shows where raw sewage flows into a river.

Where would there be fewest bloodworms?

Permission to reproduce items where third-party owned material protected by copyright is included has been sought and cleared where possible. Every reasonable effort has been made by the publisher (UCLES) to trace copyright holders, but if any items requiring clearance have unwittingly been included, the publisher will be pleased to make amends at the earliest possible opportunity.

To avoid the issue of disclosure of answer-related information to candidates, all copyright acknowledgements are reproduced online in the Cambridge Assessment International Education Copyright Acknowledgements Booklet. This is produced for each series of examinations and is freely available to download at www.cambridgeinternational.org after the live examination series.

Cambridge Assessment International Education is part of the Cambridge Assessment Group. Cambridge Assessment is the brand name of the University of Cambridge Local Examinations Syndicate (UCLES), which itself is a department of the University of Cambridge.

© UCLES 2019


https://xtremepape.rs/